Suggested work Monday 15th June
Gaeilge

This week we are revising some of the work that we have previously done in school. Keep focusing as much on spoken Gaeilge as written Gaeilge. Keep playing games that you are used to such as eye spy, bingo, hangman, matching the word to the picture and so on. All of these can be played using Irish words!

Read and complete the worksheet below. You could also test yourself! You can say the words and phrases, cover them, write them and then draw a picture to match! How many can you remember? Charades is also a fun game that you can play using the phrases and words below.

2.

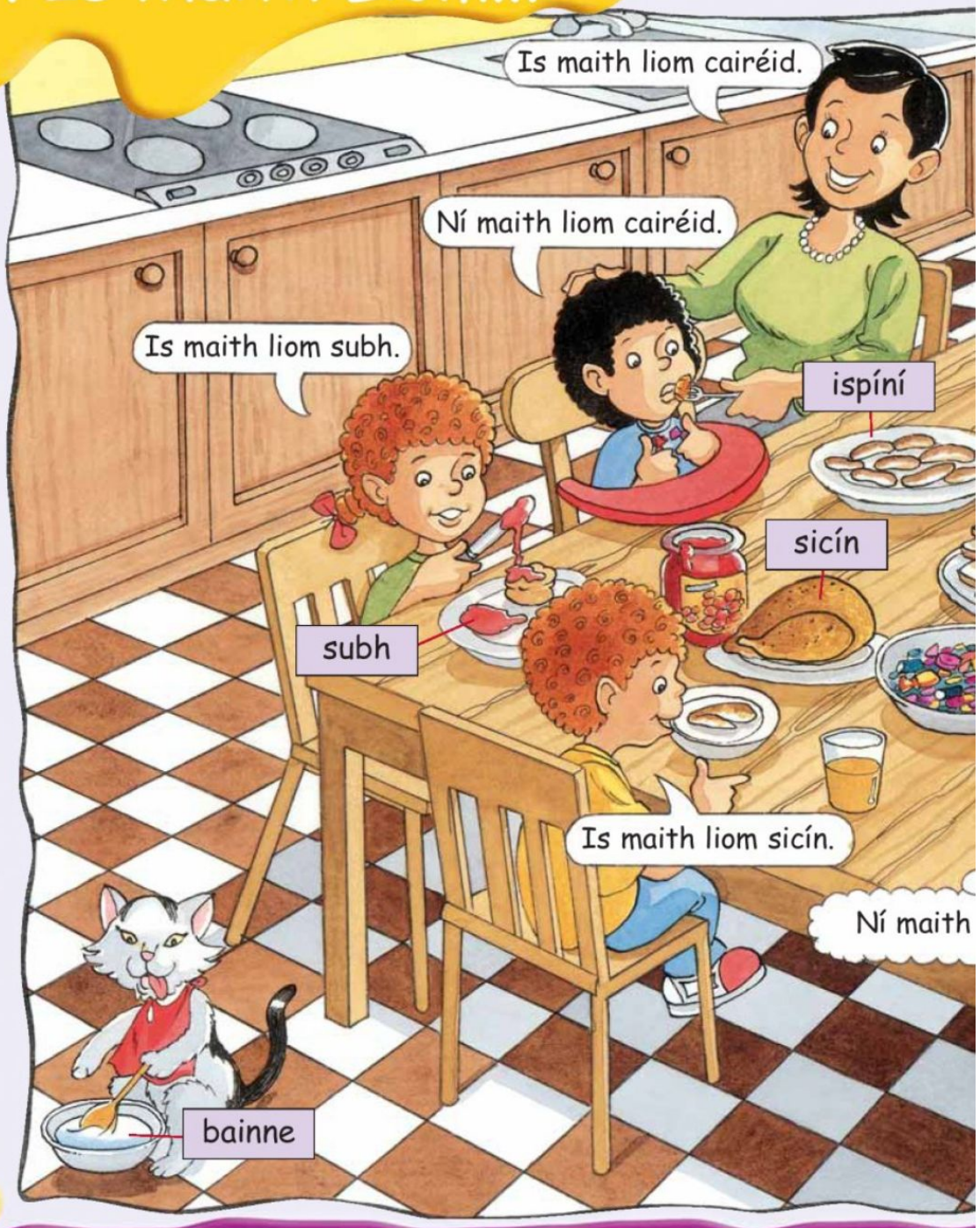

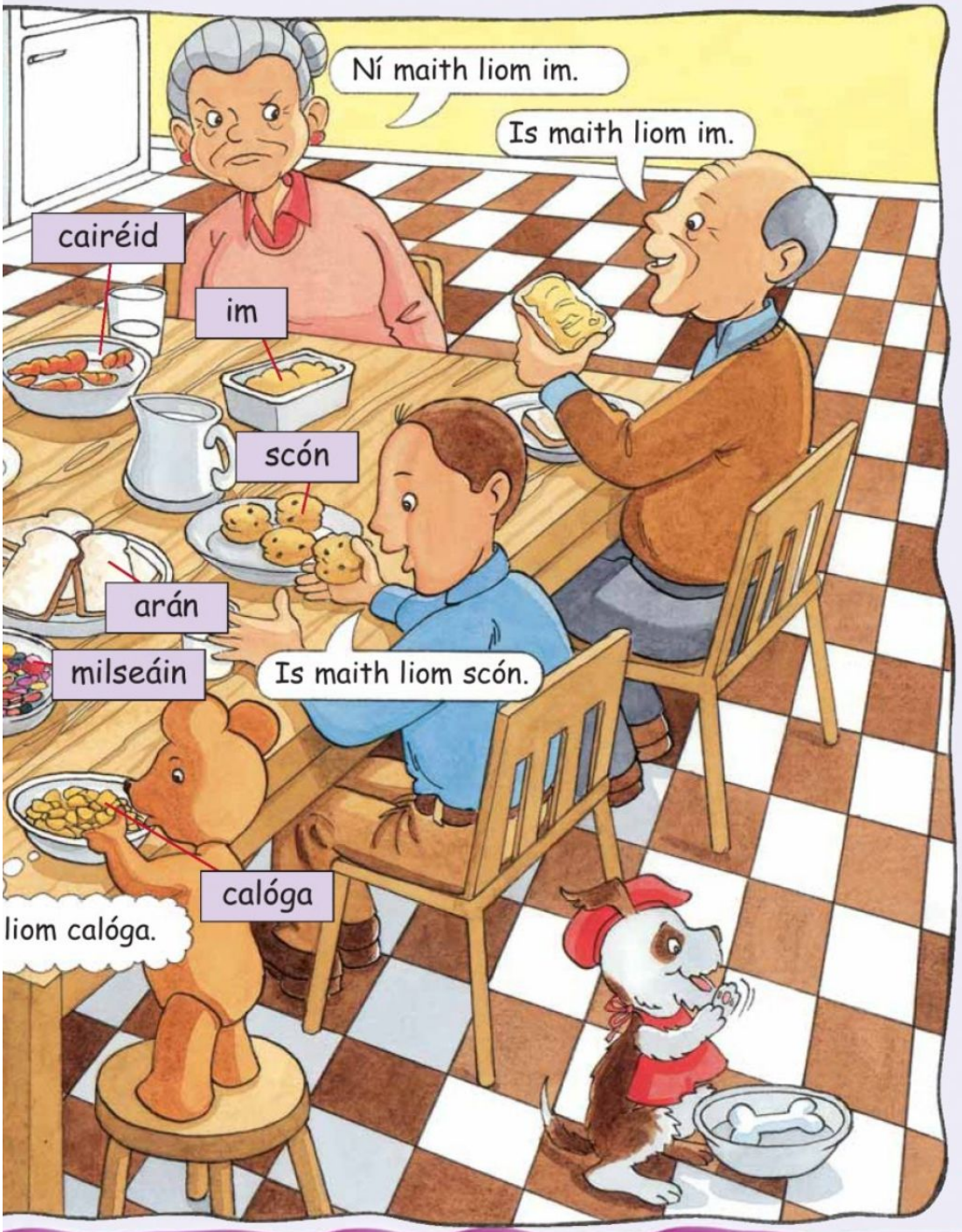

Is Maith Liom...

Ní maith liom im.
Is maith liom im.
cairéid
im
scón
arán
milseáin
Is maith liom scón.
calóga
liom calóga.

A Éist agus dathaigh.

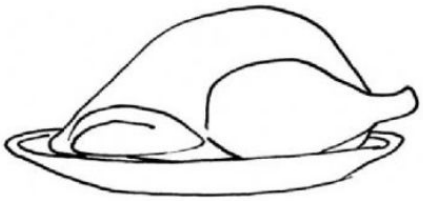 sicín	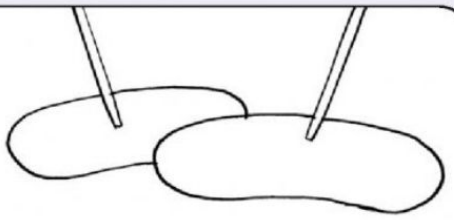 ispíní
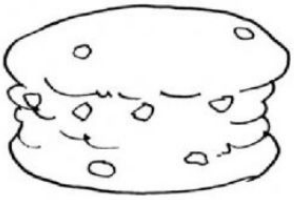 scón	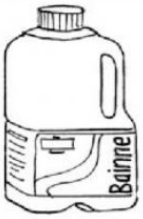 bainne
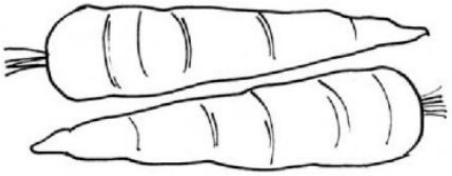 cairéid	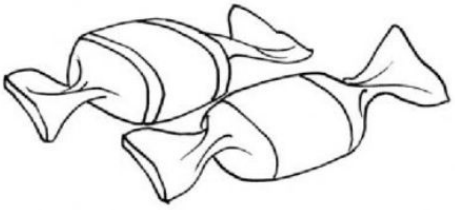 milseáin
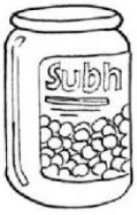 subh	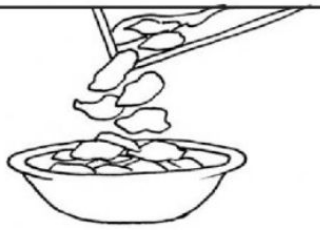 calóga

B Éist agus freagair.

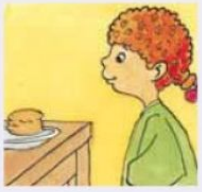

An maith leat scón?
Is maith liom scón.
Ní maith liom ispíní.

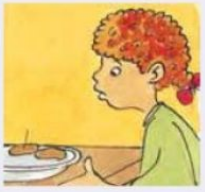

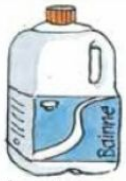

bainne

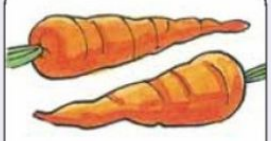
cairéid

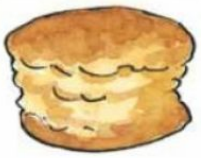
scón

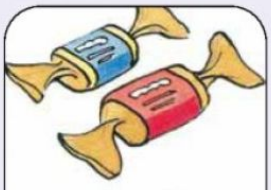
milseáin

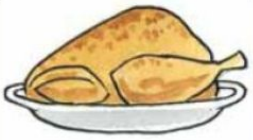
sicín

An maith leat..?

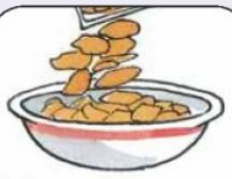
calóga

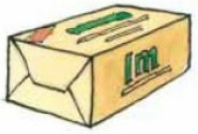

im

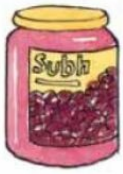

subh

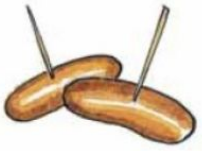
ispíní

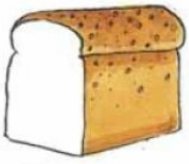
arán

English

This week your child should read “First Class Postcards”, pages 87-93, from “Fun at the Circus”. Complete the following worksheet after reading the story or complete it in your skills book if you have it. Ask your child did they enjoy this story? Why? What did you like or dislike about this story? The boys can make connections between the story and their own lives.

Activity: Take the next two bold words from the story “postcards” and “tradition” and put them into sentences.

We are also continuing with the Just Phonics book. Complete the worksheet below or in your book if you have it at home.

First Class Postcards 18

Before Reading **Brainstorming**

WALT: Read using different voices.

A What do you think of when you hear the title?

B Read the text using a voice in the jar.

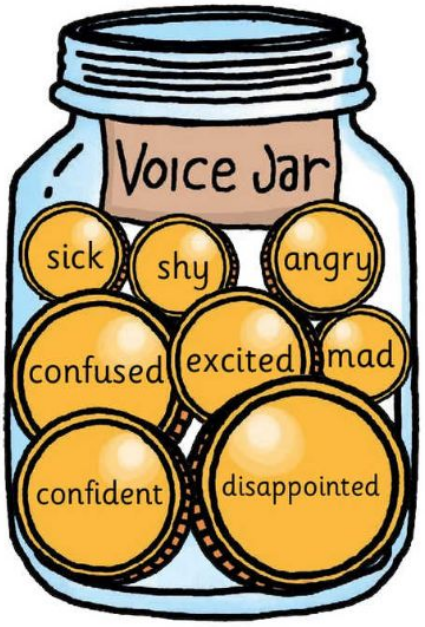

Last night, I tried to paint whiskers on his face, but he woke up after I drew the first one. He wasn't happy, especially when he tried to wash it off. I had used a permanent marker by mistake. It took a long, LONG time for it to come off. Evan is cross with me. Dad thinks I should have asked him first. Evan said he'll dress up as my cat when pigs fly. Oh well, maybe I will dress up as a cat instead of a witch.

1. Which voice did you like using the best? _____
2. Which voice did you like using the least? _____

Strand: Oral Language **Element:** Understanding LO 5
Strand: Reading **Element:** Exploring and Using LO 7

Soft c makes an s sound when it comes before i, e and y.

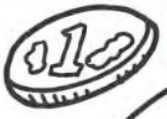

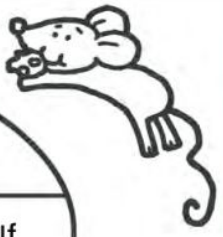

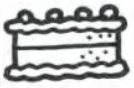

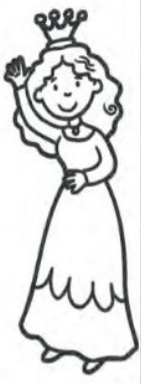

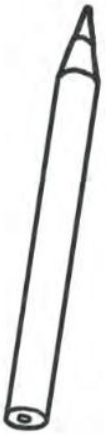

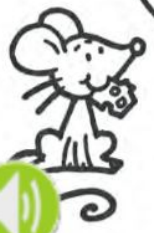

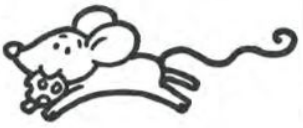

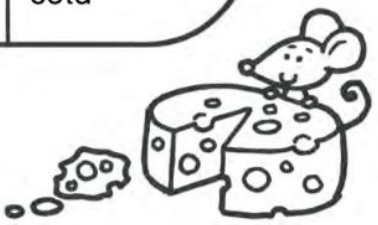

A Colour the soft c words (city) green. Colour the hard c words (card) yellow.

	ice	cell	car	
city	cake	cent	cabin	calf
price	camel	space	camera	nice
card	circle	cabin	cast	cellar
coat	dance	notice	cave	princess
cone	juice	cactus	mice	twice
cookie	rice	couch	cement	slice
cow	ace	cube	centre	grace
cup	voice	place	cuckoo	pencil
	coral	colour	face	cold

B Your teacher will read a sentence. Listen carefully. Write the sentence here.

_____

Objective: to read words containing the soft c and hard c sounds.

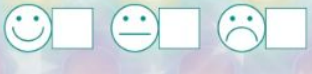

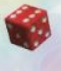

Dictation for page 72: Emer rolls the dice.

Maths

Where required for maths work this week allow your child to use the hundred square or the number line 0-100. These can be found in this document or on our class blogs. Complete the worksheets below or complete it in your copy. We are focusing on revision this week.

Money 3

Shopping

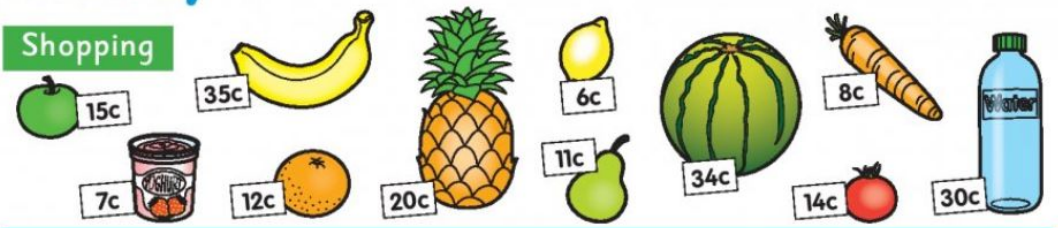

1. Find the cost of each bag (use the items above).

(a) 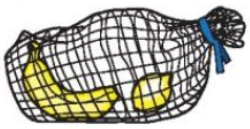 ____ c

(b) 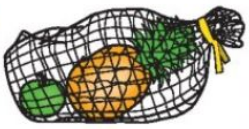 ____ c

(c) 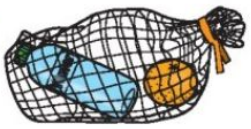 ____ c

(d) 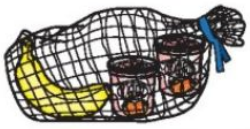 ____ c

(e) 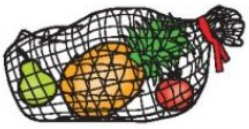 ____ c

(f) 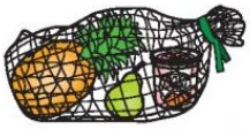 ____ c

2. Complete using the items at the top of the page.

	Buy	Cost	Change out of 50c	Draw the coins needed to show the change
(a)	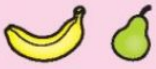	____ c	____ c	
(b)	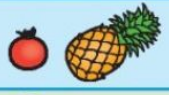	____ c	____ c	
(c)	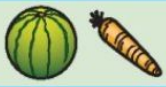	____ c	____ c	

Challenge

Iggy has 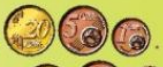 .

Ziggy has 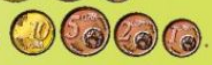 .

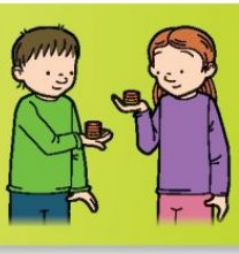

Who has least and by how much?

____ has least by ____ c

My 0 to 100 Number Line

0 1 2 3 4 5 6 7 8 9 10 11 12 13 14 15 16 17 18 19 20 21 22 23 24 25

26 27 28 29 30 31 32 33 34 35 36 37 38 39 40 41 42 43 44 45 46 47 48 49 50

51 52 53 54 55 56 57 58 59 60 61 62 63 64 65 66 67 68 69 70 71 72 73 74 75

76 77 78 79 80 81 82 83 84 85 86 87 88 89 90 91 92 93 94 95 96 97 98 99 100

100 Square

1	2	3	4	5	6	7	8	9	10
11	12	13	14	15	16	17	18	19	20
21	22	23	24	25	26	27	28	29	30
31	32	33	34	35	36	37	38	39	40
41	42	43	44	45	46	47	48	49	50
51	52	53	54	55	56	57	58	59	60
61	62	63	64	65	66	67	68	69	70
71	72	73	74	75	76	77	78	79	80
81	82	83	84	85	86	87	88	89	90
91	92	93	94	95	96	97	98	99	100

twinkl visit twinkl.com

S.P.H.E

My 5 Days of Kindness

Each day, I will record what act of kindness I did that day.

Day 1 _____

Who I was kind to? _____

What did I do? _____

Day 2 _____

Who I was kind to? _____

What did I do? _____

Day 3 _____

Who I was kind to? _____

What did I do? _____

Day 4 _____

Who I was kind to? _____

What did I do? _____

Day 5 _____

Who I was kind to? _____

What did I do? _____

twinkl

visit twinkl.ie

Lego Challenge

Build something you find on a farm.

Answer sheet:

1. Find the cost of each bag (use the items above).

(a) 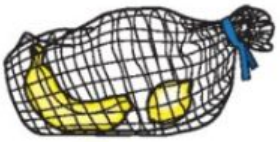

41 c

(b) 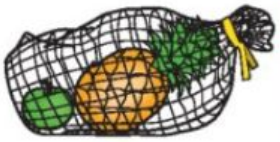

35 c

(c) 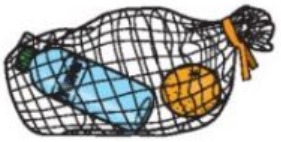

42 c

(d) 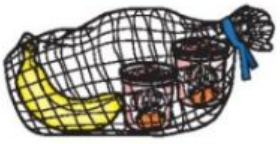

49 c

(e) 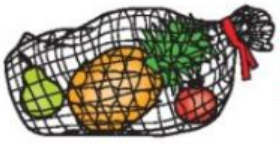

45 c

(f) 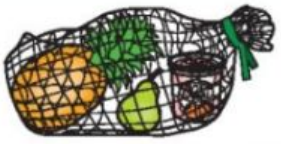

38 c

2. Complete using the items at the top of the page.

	Buy	Cost	Change out of 50c	Draw the coins needed to show the change
(a)	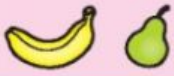	46 c	4 c	2c + 2c
(b)	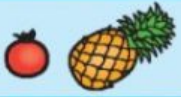	34 c	16 c	10c + 5c + 1c
(c)	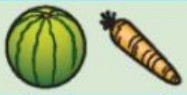	42 c	8 c	5c + 2c + 1c

Challenge

Iggy has 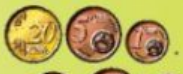 .

Ziggy has 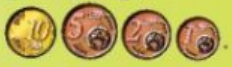 .

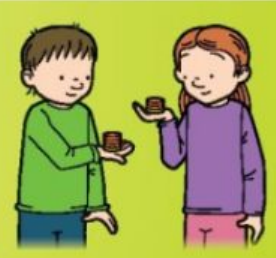

Who has least and by how much?

Ziggy has least by 8 c